The Missing Tooth

Directions: Write the missing number to solve the equation.

1. 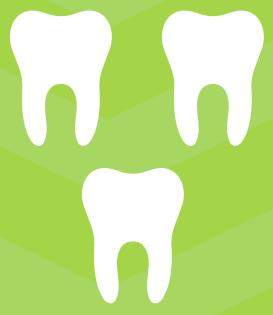 + ☐ = 5

2. 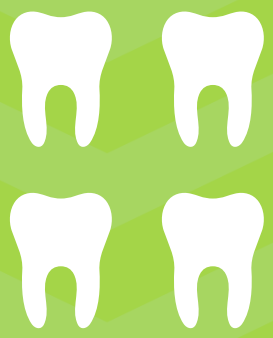 + ☐ = 8

3. 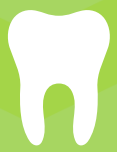 + ☐ = 3

How many missing teeth do you have? ☐

© 2019 by White Garment Publishing Group, LLC. All rights reserved.